Name: _____ Datum: _____

Schreibe die Anzahl in die Kästchen. 1 2 3 4

ZR 1–4

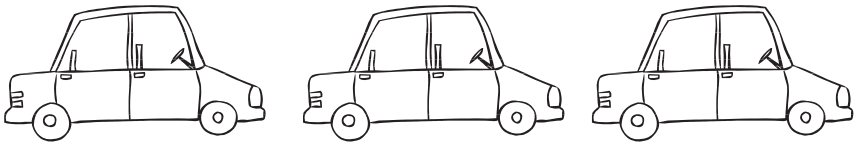	
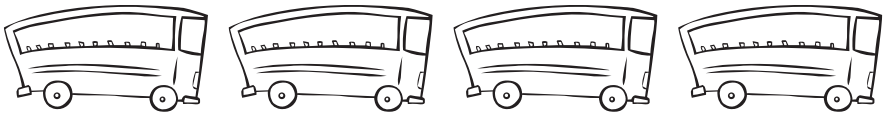	
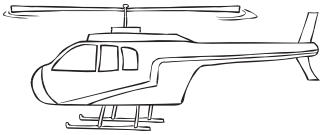	
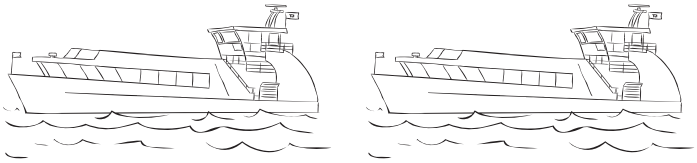	
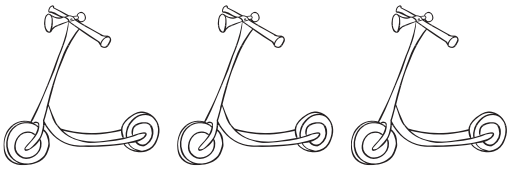	
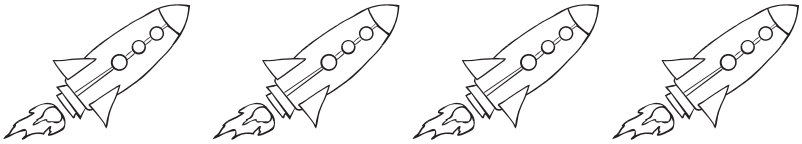	
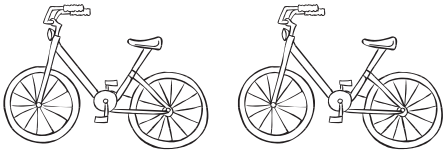	
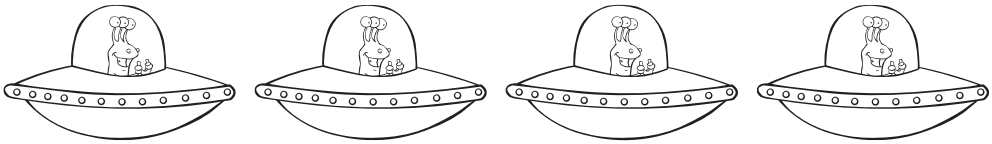	
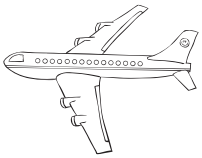	

© Persen Verlag

Name: _____ Datum: _____

Schreibe die Anzahl in die Kästchen. 1 2 3 4 **ZR 1–4**

●●●○○ ○○○○○	
●●●●○ ○○○○○	
●●○○○ ○○○○○	
●○○○○ ○○○○○	
●●●●○ ○○○○○	
●●○○○ ○○○○○	
●○○○○ ○○○○○	
●●●●○ ○○○○○	
●●●○○ ○○○○○	

© Persen Verlag

Name: _____ Datum: _____

Schreibe die Anzahl auf. 1 2 3 4 **ZR 1–4**

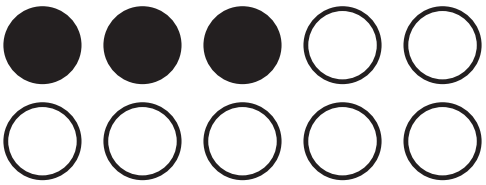

_____

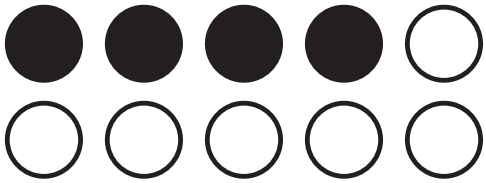

_____

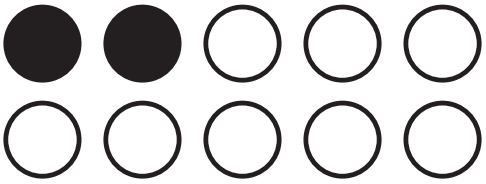

_____

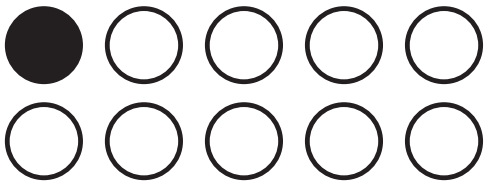

_____

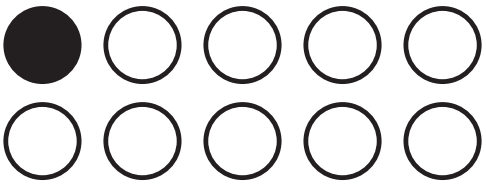

_____

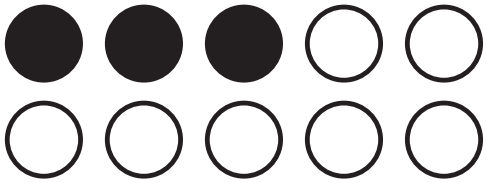

_____

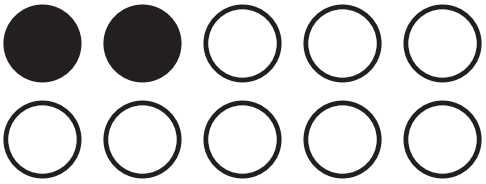

_____

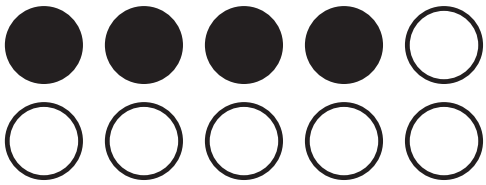

_____

© Persen Verlag

Name: _____ Datum: _____

Wie viele Perlen sind auf der Schnur? 1 2 3 4

ZR 1–4

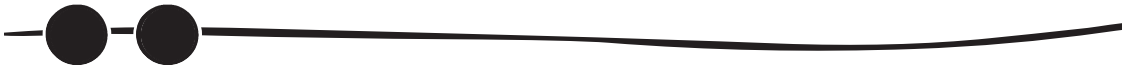	
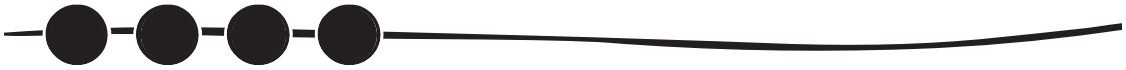	
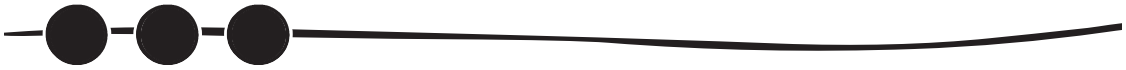	
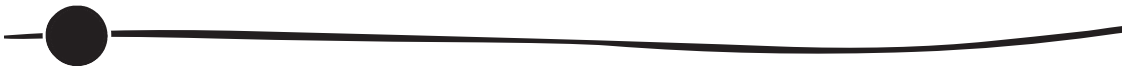	
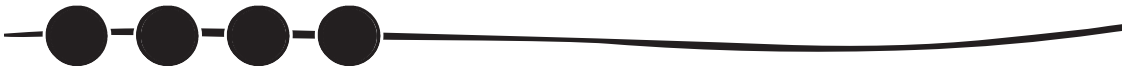	
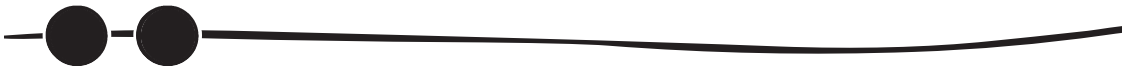	
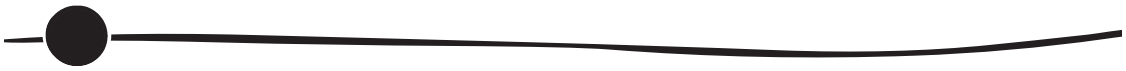	
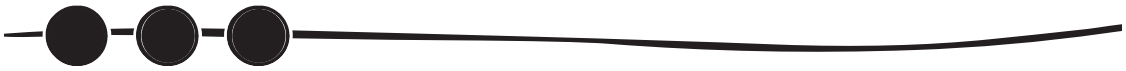	
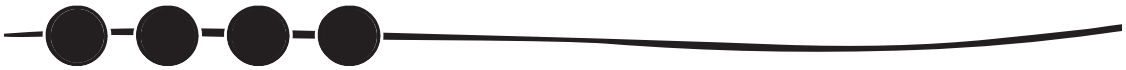	
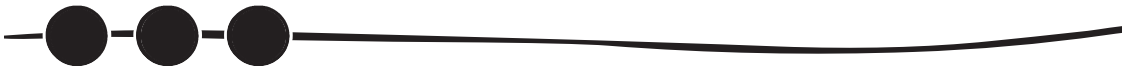	
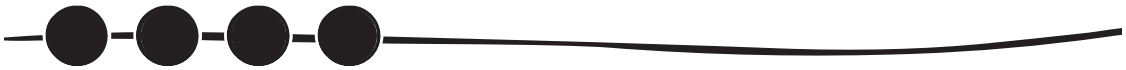	

© Persen Verlag

Name: _____ Datum: _____

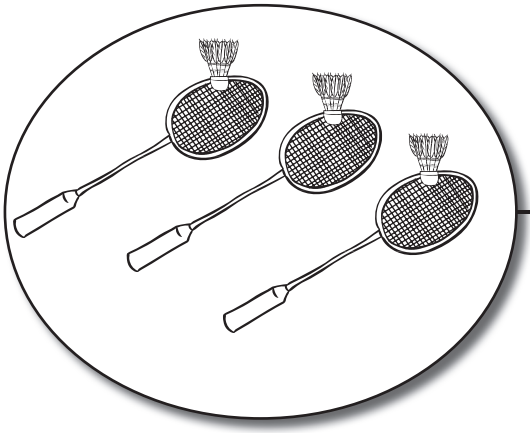

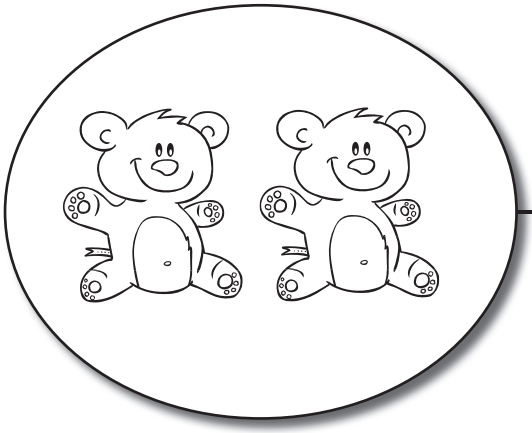

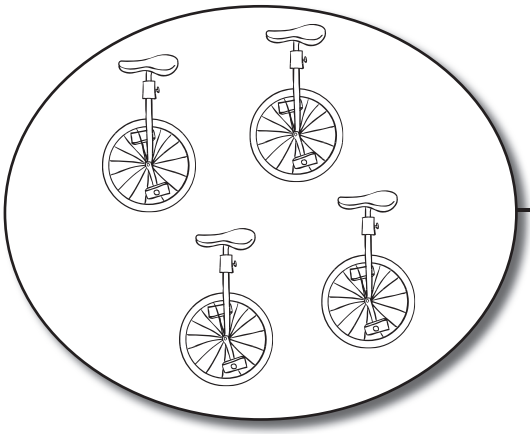

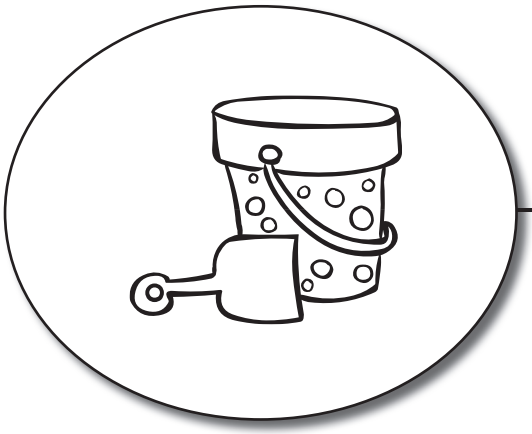

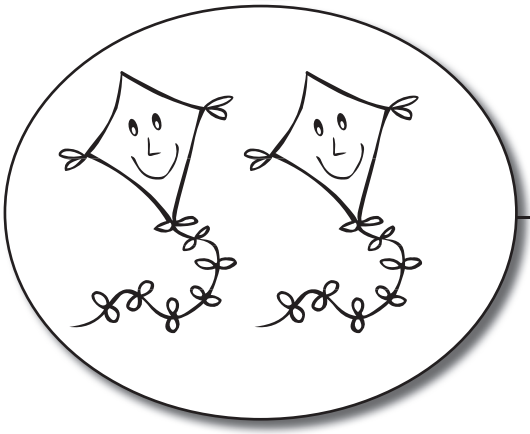

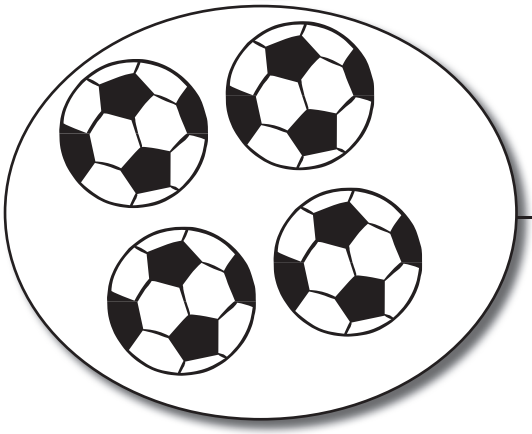

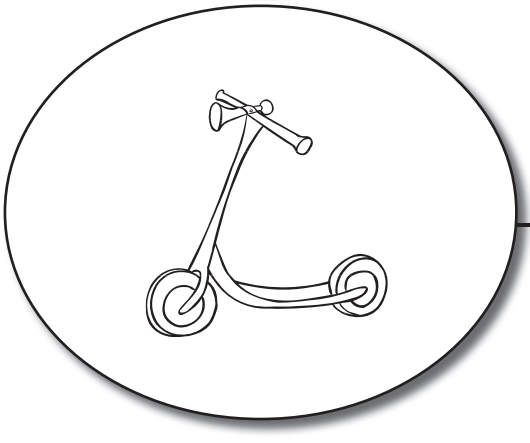

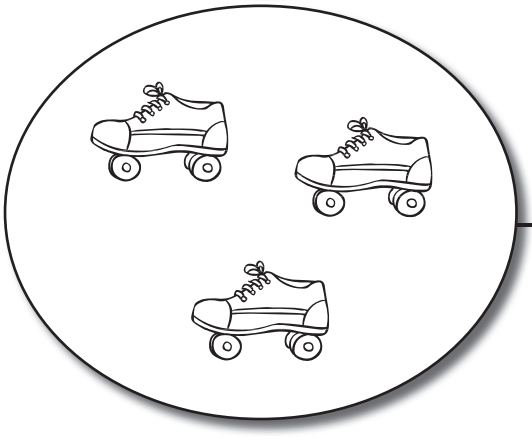

Schreibe die Anzahl in die Kästchen. 1 2 3 4 **ZR 1–4**

© Persen Verlag

Name: _____ Datum: _____

Male die Anzahl aus. **ZR 1–4**

○ ○ ○ ○ ○ ○ ○ ○ ○ ○	3
○ ○ ○ ○ ○ ○ ○ ○ ○ ○	2
○ ○ ○ ○ ○ ○ ○ ○ ○ ○	4
○ ○ ○ ○ ○ ○ ○ ○ ○ ○	1
○ ○ ○ ○ ○ ○ ○ ○ ○ ○	3
○ ○ ○ ○ ○ ○ ○ ○ ○ ○	2
○ ○ ○ ○ ○ ○ ○ ○ ○ ○	1
○ ○ ○ ○ ○ ○ ○ ○ ○ ○	4
○ ○ ○ ○ ○ ○ ○ ○ ○ ○	2
○ ○ ○ ○ ○ ○ ○ ○ ○ ○	3
○ ○ ○ ○ ○ ○ ○ ○ ○ ○	4

© Persen Verlag

Name: _____ Datum: _____

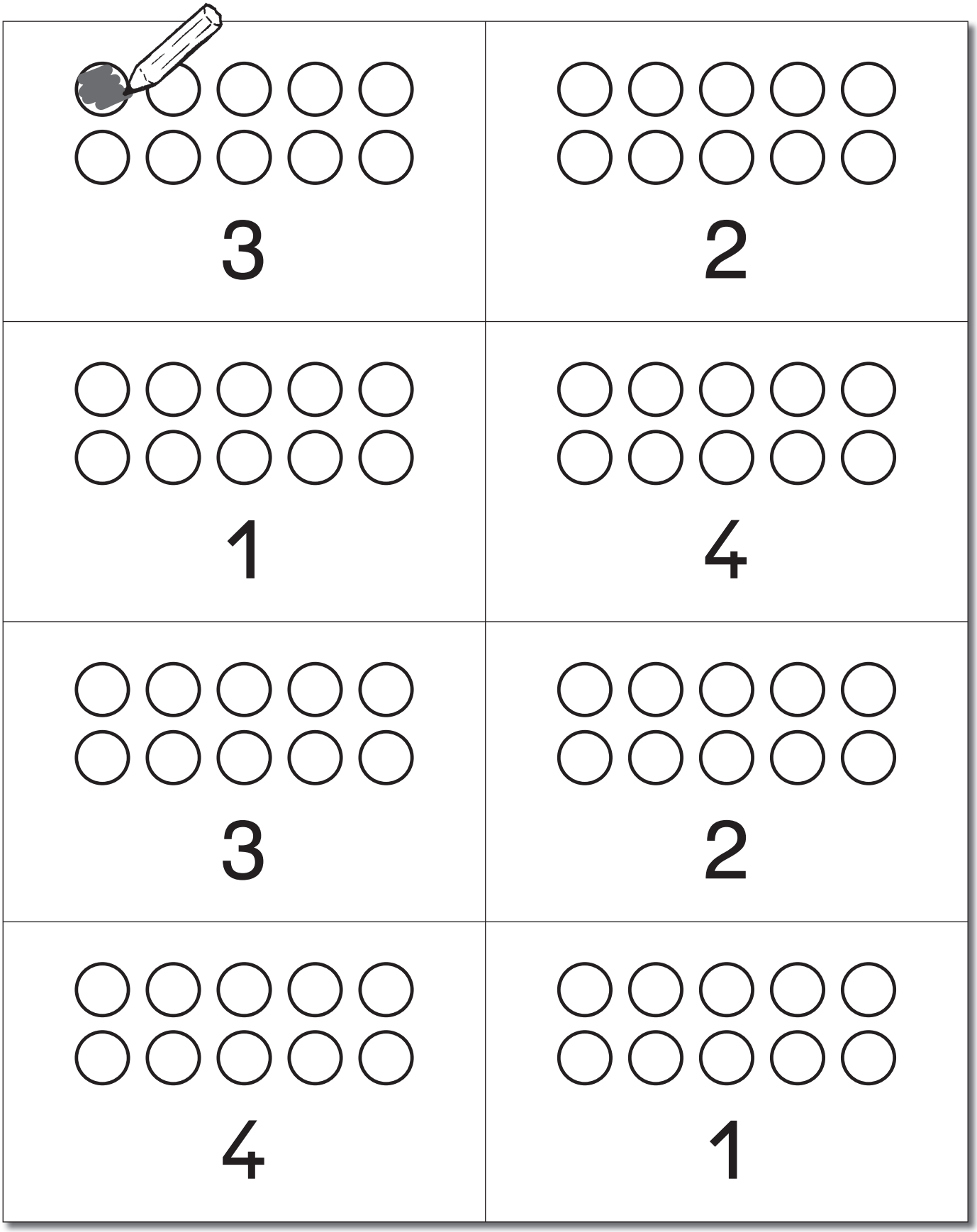

Male die Anzahl aus. **ZR 1–4**

© Persen Verlag

Name: _____ Datum: _____

Male Perlen auf die Schnur. **ZR 1–4**

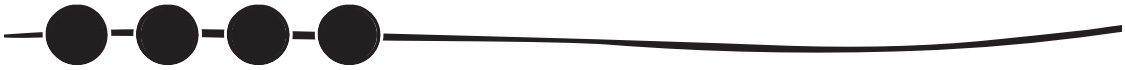	4
	3
	1
	2
	3
	4
	1
	2
	3
	2
	4

© Persen Verlag